Name _____ Date _____

Area and Volume Classwork Packet Class _____

Directions: Carefully read and follow the directions below for each page in the packet. This classwork packet is due Friday, February 5th.

Assignment 1:

- Draw the base of each compound figure on the attached graph paper. Be sure to label each picture with the correct question number.
- Calculate the area of the base by counting the number of square units of each compound figure.
- Calculate the volume of each compound figure by multiplying the area of the base by the height.

Assignment 2:

- Draw the base of each compound figure on the attached graph paper. ***If only the area of the base is given then create a rectangular base that equals the given area.*** Be sure to label each picture with the correct question number.
- Record the length and width of the base and its area inside of the diagram on the graph paper.

Assignment 3:

- Calculate the area of the base. Remember: the base is the side that the prism is sitting on!
- Calculate the volume based on the area.

Assignment 4:

- Calculate the volume of each rectangular prism.

Assignment 5:

- Draw the base of each compound figure on the attached graph paper. ***Use the shaded side as the base!*** Be sure to label each picture with the correct question number.
- Calculate the area of the base by counting the number of square units of each compound figure.
- Calculate the volume of each compound figure by multiplying the area of the base by the height.

Follow directions below!

Calculating Volume

Name: _____ Date: _____

Calculate the volume of each solid.

① Draw the base on graph paper provided
② Count the units inside the figure to determine the area.
③ Mult. the area by the height to determine volume.

(1)

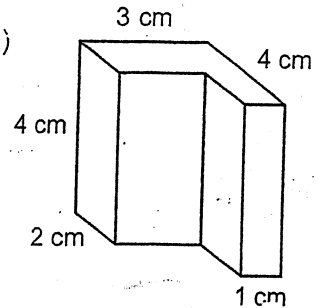

Volume: A = cm^2
V = cm^3

(2)

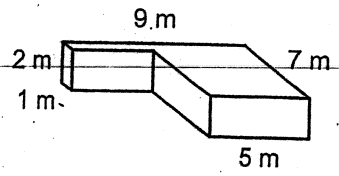

A = m^2
Volume: m^3

(3)

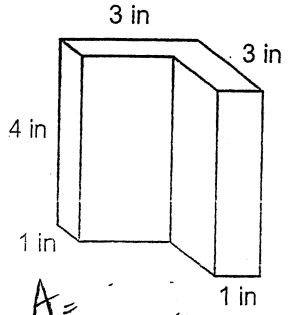

A = _____
Volume: _____

(4)

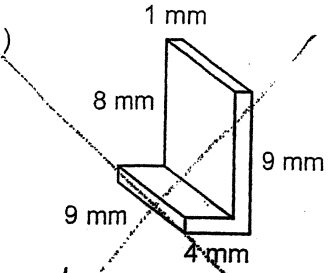

Volume: _____

(5)

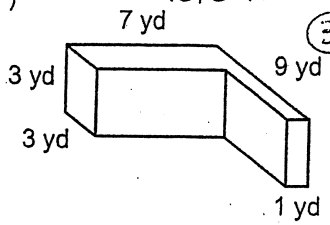

A = _____
Volume: _____

(6)

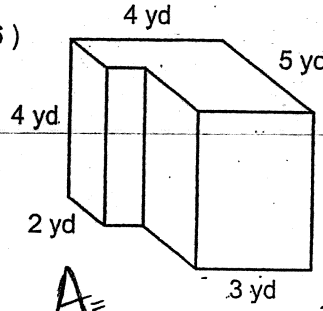

A = _____
Volume: _____

(7)

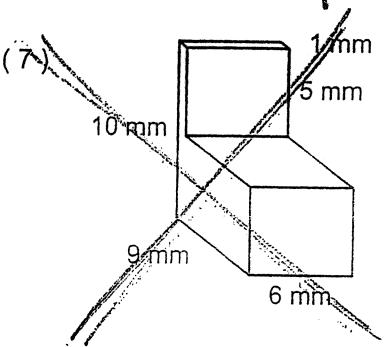

Volume: _____

(8)

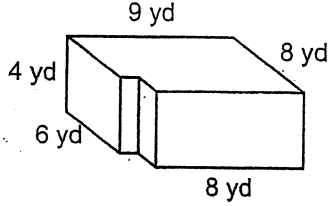

A = _____
Volume: _____

(10)

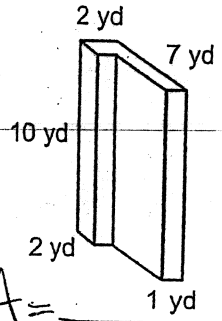

A = _____
Volume: _____

(11)

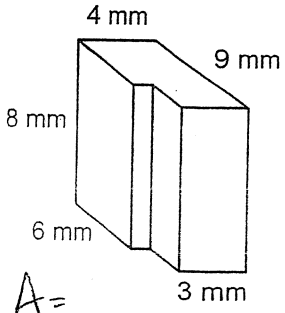

A = _____
Volume: _____

(12)

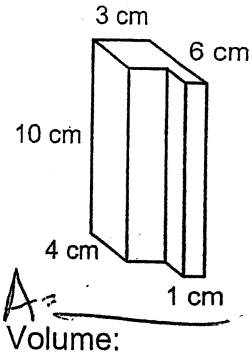

A = _____
Volume: _____

Copyright ©2015 WorksheetWorks.com

Assignment 1

1-CENTIMETER GRID PAPER

Copyright 2003 www.etacuisenaire.com

Assignment 4

1-CENTIMETER GRID PAPER

Copyright 2003 www.etacuisenaire.com

Assignment 1

Finding Volume Name:

Find the volume of each rectangular prism. Remember V = BH and V=L×W×H

On attached graph paper draw a possible base.

1) 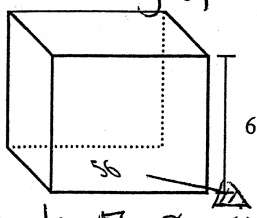

Example 7x8=56
(Draw diagram on graph paper)

2) 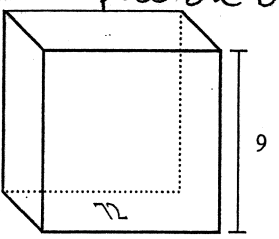

3) 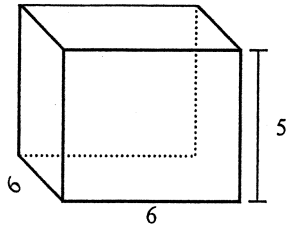

4) 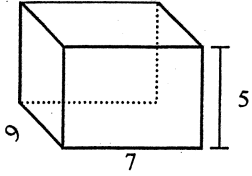

5) 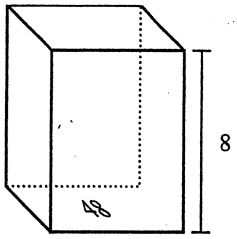

6) 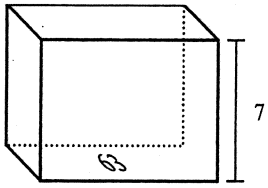

7) 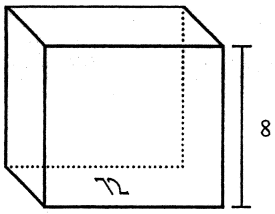

8) 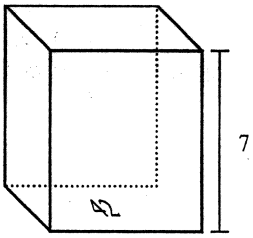

9) 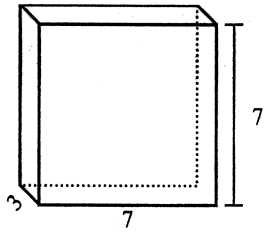

10) 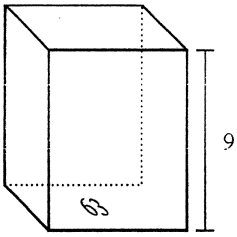

11) 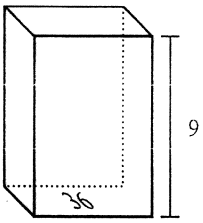

12) 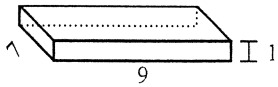

13) 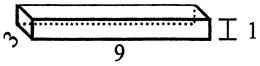

14) 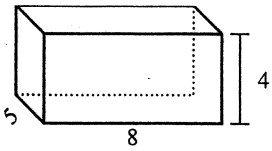

15) 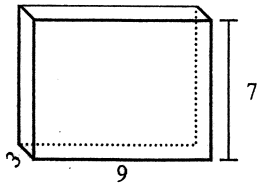

Answers

1. V = 336 units³ (56 x 6)
2. V=
3. V=
4. V=
5. V=
6. V=
7. V=
8. V=
9. V=
10. V=
11. V=
12. V=
13. V=
14. V=
15. V=

Assignment 2

1-10	93	87	80	73	67	60	53	47	40	33
11-15	87	80	73	67	0					

1-CENTIMETER GRID PAPER

Copyright 2003 www.etacuisenaire.com

Assignment 2

1-CENTIMETER GRID PAPER

Copyright 2003 www.etacuisenaire.com

Assignment 7

Finding Volume Of Rectangular Prisms

Name:

Find the volume of each of the rectangular prisms. Measured in cm (not to scale).

1)

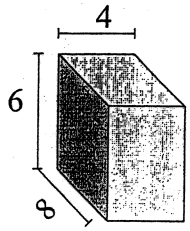

Area of base = _____

Volume = _____

2)

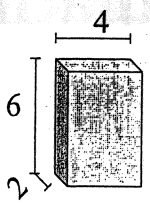

Area of base = _____

Volume = _____

3)

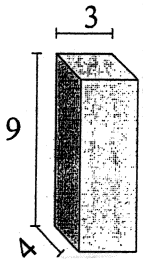

Area of base = _____

Volume = _____

4)

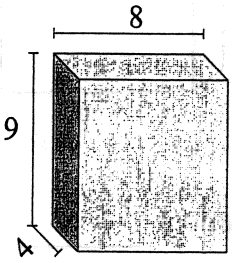

Area of base = _____

Volume = _____

5)

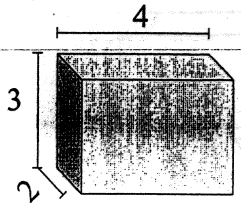

Area of base = _____

Volume = _____

6)

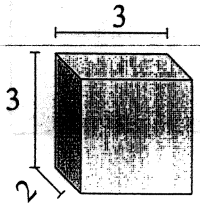

Area of base = _____

Volume = _____

7)

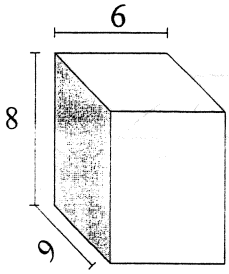

Area of base = _____

Volume = _____

8)

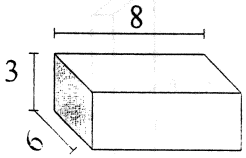

Area of base = _____

Volume = _____

9)

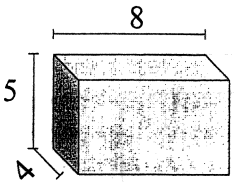

Area of base = _____

Volume = _____

10)

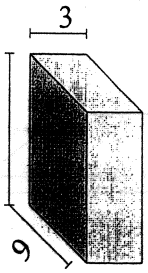

Area of base = _____

Volume = _____

Answers

1. _____
2. _____
3. _____
4. _____
5. _____
6. _____
7. _____
8. _____
9. _____
10. _____

Assignment 3

Calculating Volume

Name: _____ **Date:** _____

Calculate the volume of each solid.

(1)

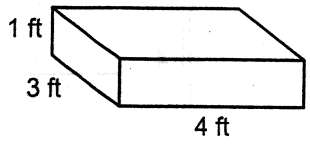

Volume: _____

(2)

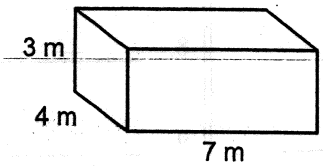

Volume: _____

(3)

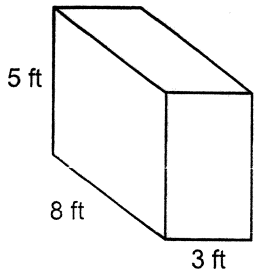

Volume: _____

(4)

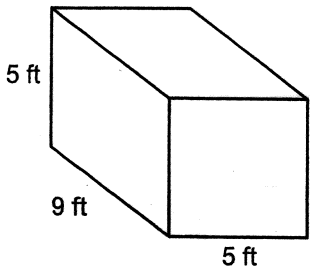

Volume: _____

(5)

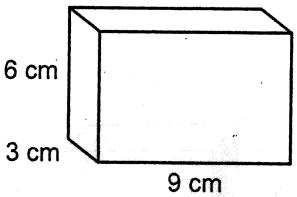

Volume: _____

(6)

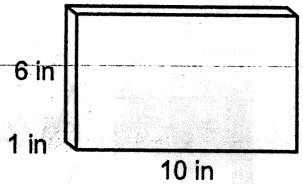

Volume: _____

(7)

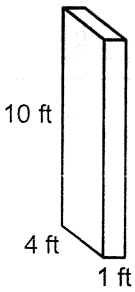

Volume: _____

(8)

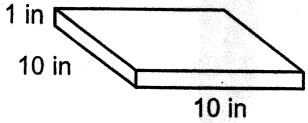

Volume: _____

(9)

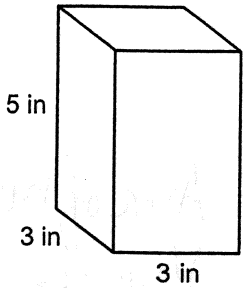

Volume: _____

(10)

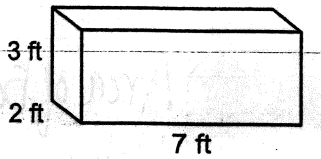

Volume: _____

(11)

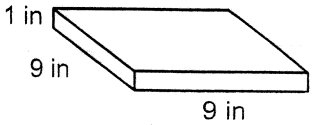

Volume: _____

(12)

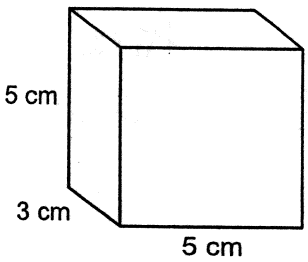

Volume: _____

Copyright ©2015 WorksheetWorks.com

Assignment 4

Calculating Volume

Name: _____ **Date:** _____

Calculate the volume of each solid. (break into 2 rectangular prisms. Find individual volume and add together.)

(1)

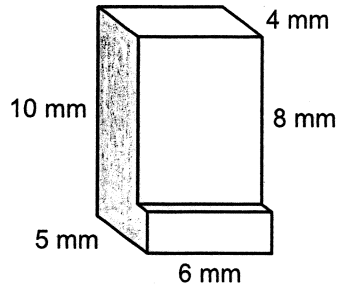

Volume: _____

(2)

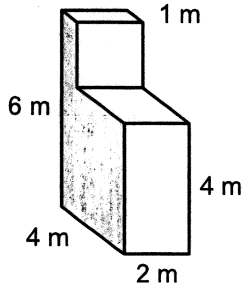

Volume: _____

(3)

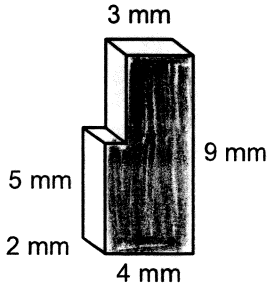

Volume: _____

(4)

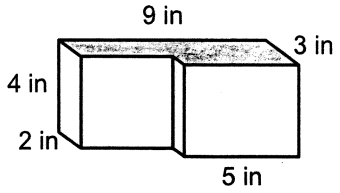

Volume: _____

(5)

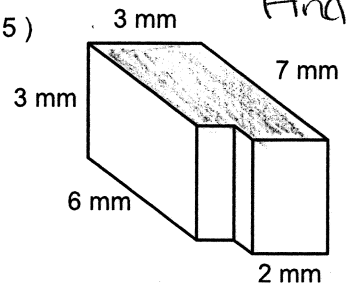

Volume: _____

(6)

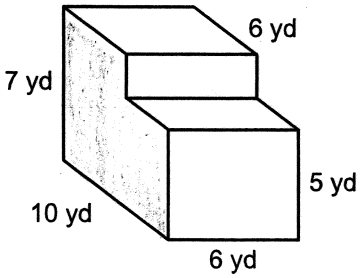

Volume: _____

(7)

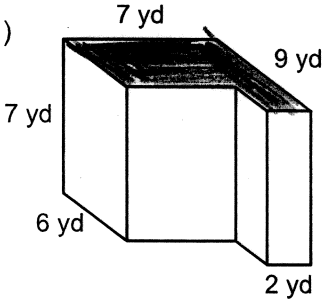

Volume: _____

(8)

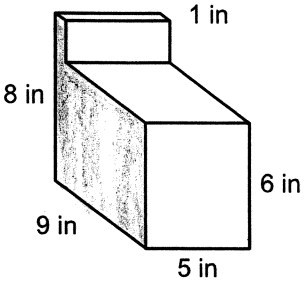

Volume: _____

(9)

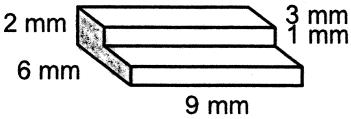

Volume: _____

(10)

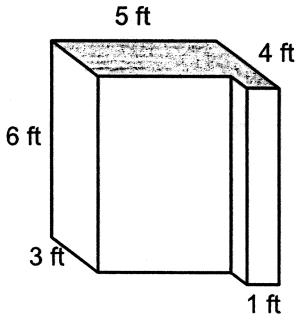

Volume: _____

(11)

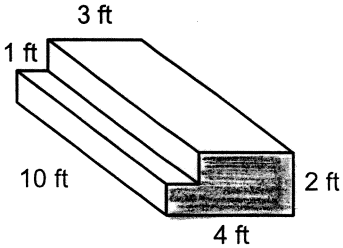

Volume: _____

(12)

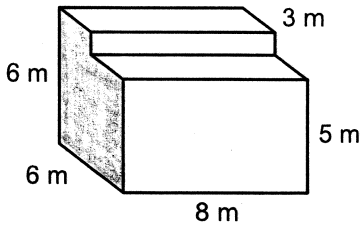

Volume: _____

Copyright ©2015 WorksheetWorks.com

Assignment 5

1-CENTIMETER GRID PAPER

Copyright 2003 www.etacuisenaire.com

Assignment 5

1-CENTIMETER GRID PAPER

Copyright 2003 www.etacuisenaire.com

Assignment 5